Write the amount of liquid under each container.

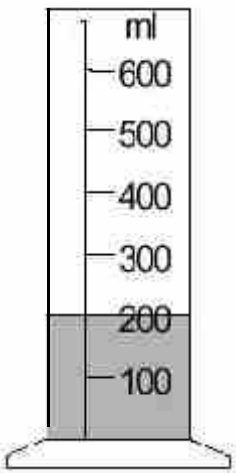

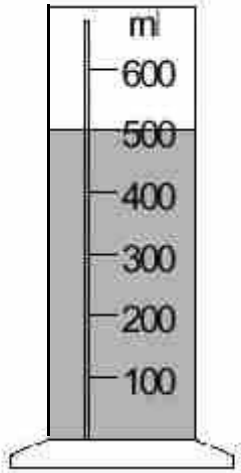

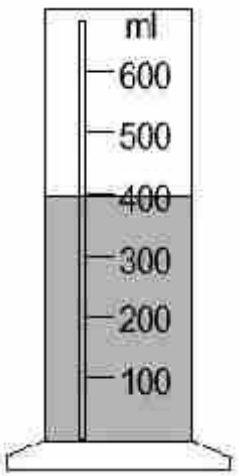

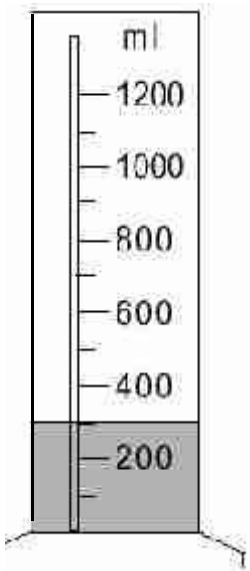

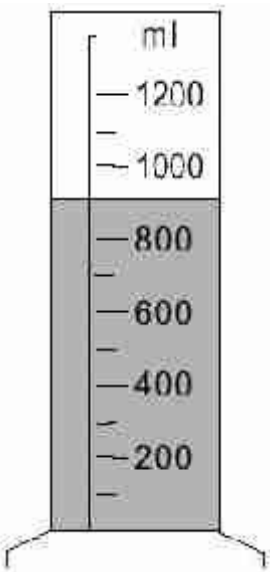

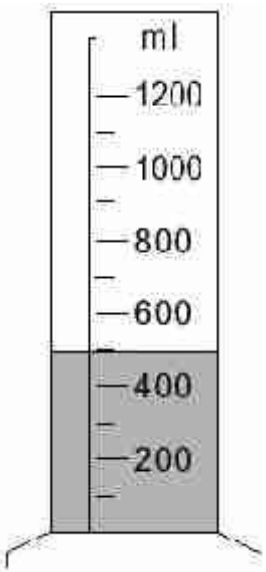

Show the amount of liquid in each container.

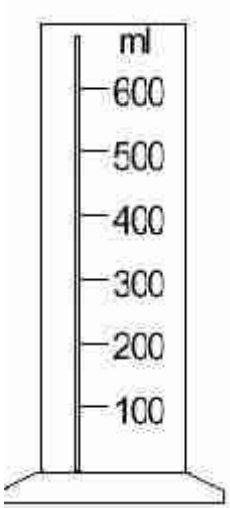

400 ml

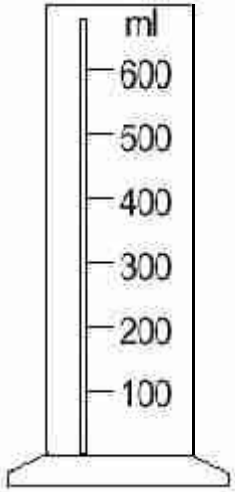

150 ml

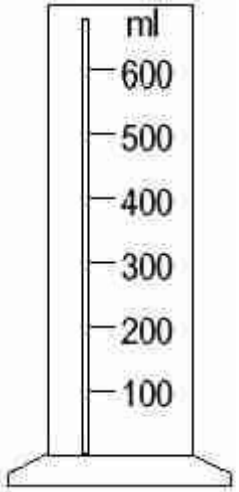

450 ml

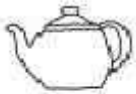

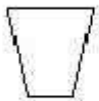

A teapot holds 5 mugs of tea.
How much would 3 teapots

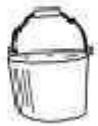

A jug holds 4 litres of water.
How many half litre glasses
can you fill?

You have 80 litres of water.
How many 10 litre buckets
can you fill?