3	3	3	3	3	3	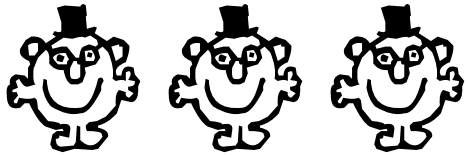
3						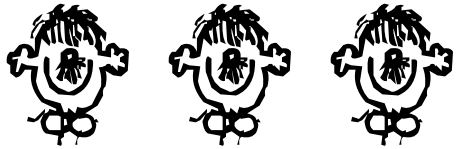
3						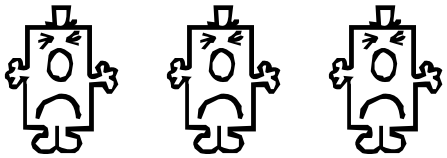
3						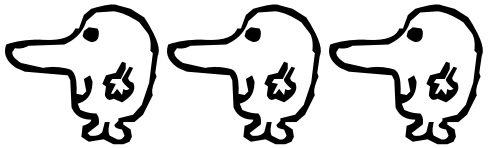
3						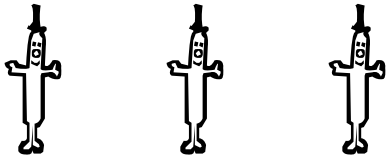
3						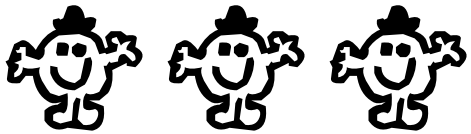

4	4	4	4	4
4				
4				
4				
4				
4				

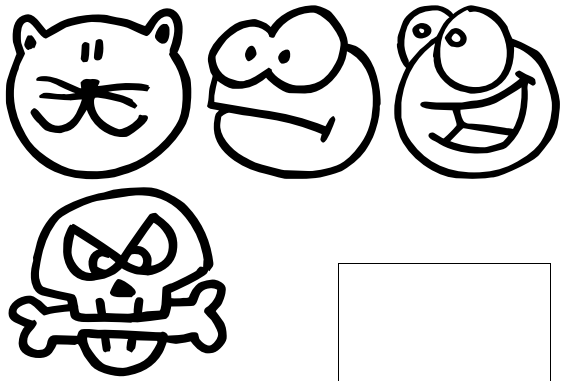

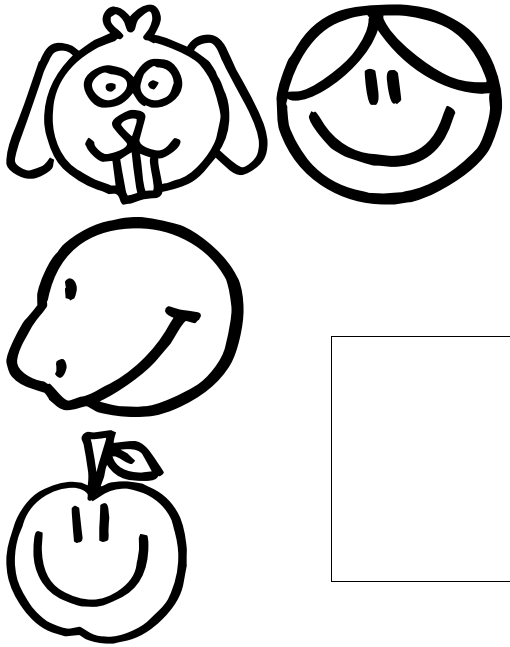

How many?